Smart Kids SERIES

THE ULTIMATE Mathematics

PREP

WORKBOOK

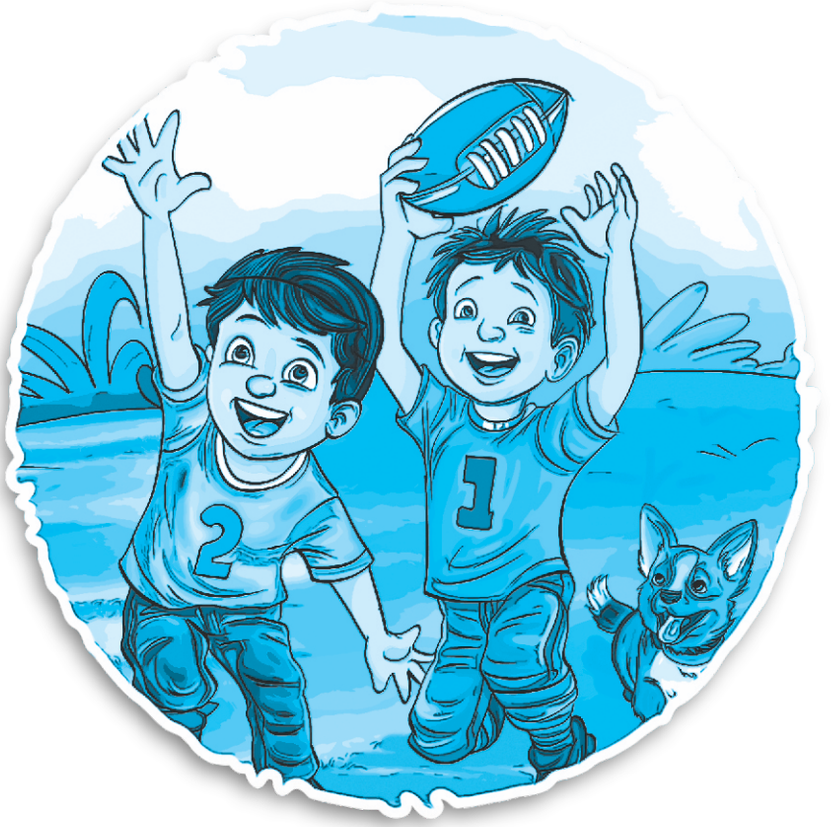

Name: _____

Class: _____ Section: _____

School: _____

Contents

No.	CHAPTERS	Page No.
1.	Count Up to 10	3
2.	Comparing Numbers	9
3.	Addition within 5 by Fingers	11
4.	Subtraction within 5 by Fingers	13
5.	Position (In/On)	15
6.	Position (Over/Under)	16
7.	Position (Up/Down)	17
8.	Before/Between/After	18
9.	Ordinal Numbers	19
10.	Count Up to 20	21
11.	Tens and Ones	25
12.	Comparing Numbers	27
13.	Addition within 10 by Tally Marks	29
14.	Subtraction within 10 by Tally Marks	31
15.	Shapes	33
16.	3D Shapes	37
17.	Count Up to 30	39
18.	Tens and Ones	42
19.	Comparing Numbers	43
20.	Addition within 10 by Number Bonds	45
21.	Subtraction within 10 by Number Bonds	47
22.	Comparing Size/Height/Length...	49
23.	Count Up to 40	55
24.	Tens and Ones	58
25.	Comparing Numbers	59
26.	Addition within 5 by Number Line	62
27.	Subtraction within 5 by Number Line	64
28.	Money/Currency	66
29.	Count Up to 50	67
30.	Tens and Ones	69
31.	Comparing Numbers	70
32.	Addition within 10 by Number Line	72
33.	Subtraction within 10 by Number Line	74
34.	Time	76
35.	Day and Night	78

Teacher's Bag

Count Up to 10

1.

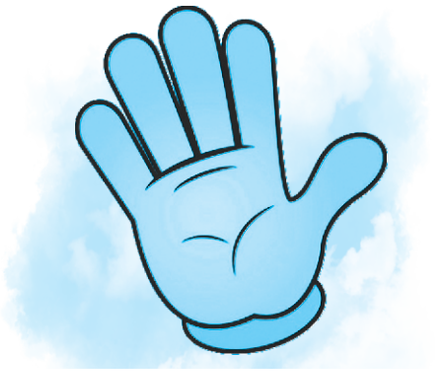

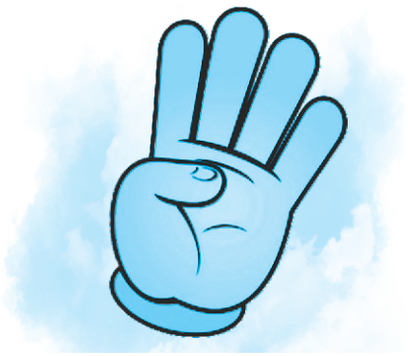

Count the fingers and write the number.

2. Count the objects and write the number with their number name.

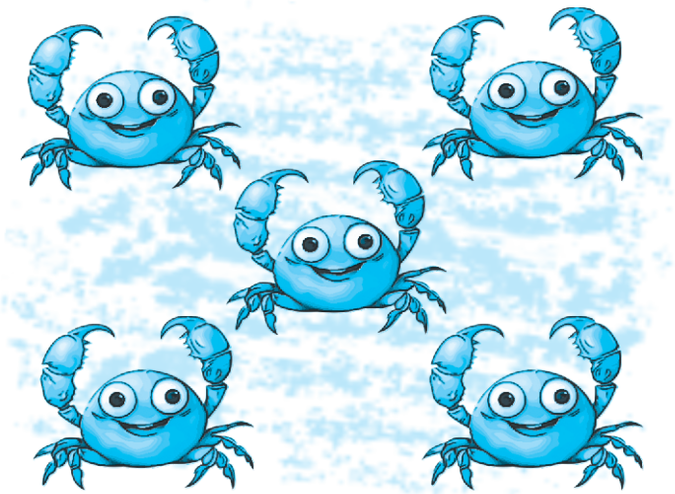

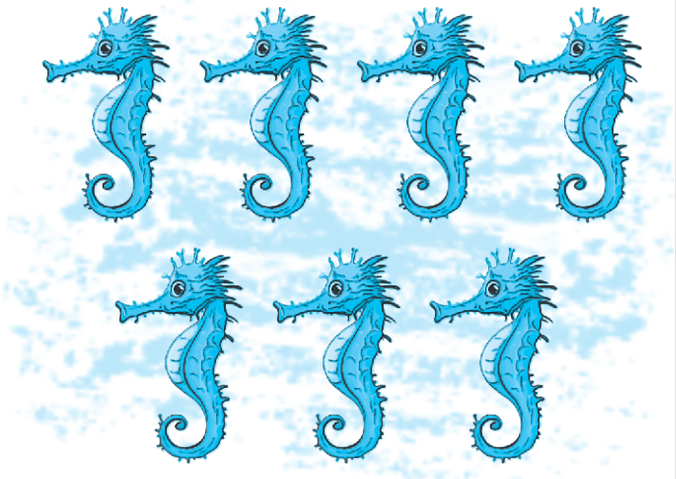

3 **Count the objects and write the number. One is done for you.**

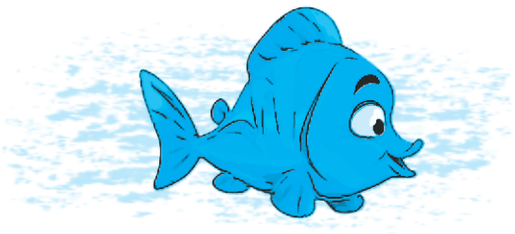

1	one

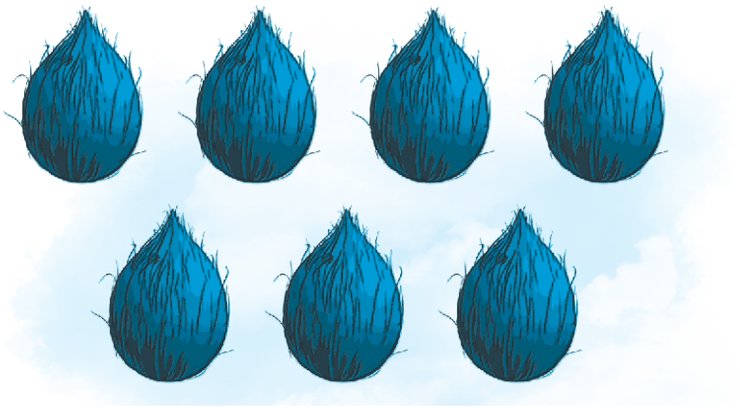

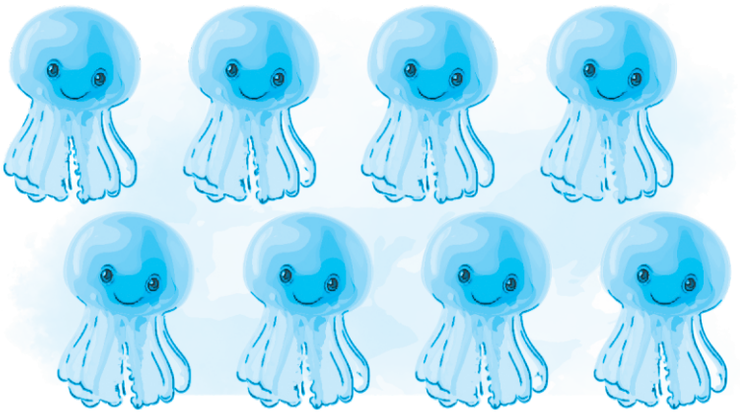

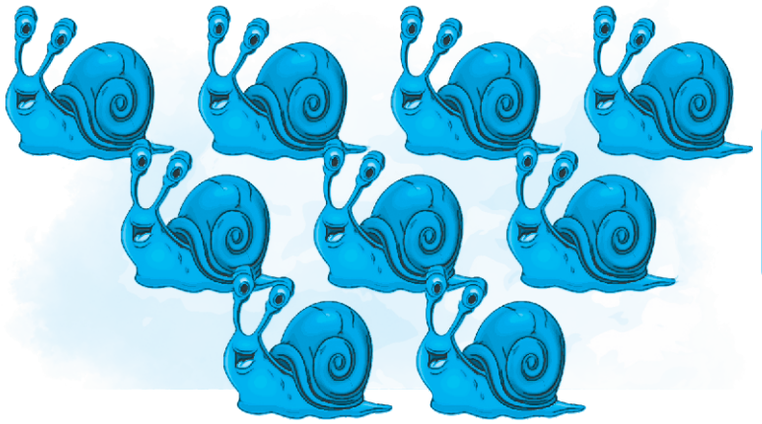

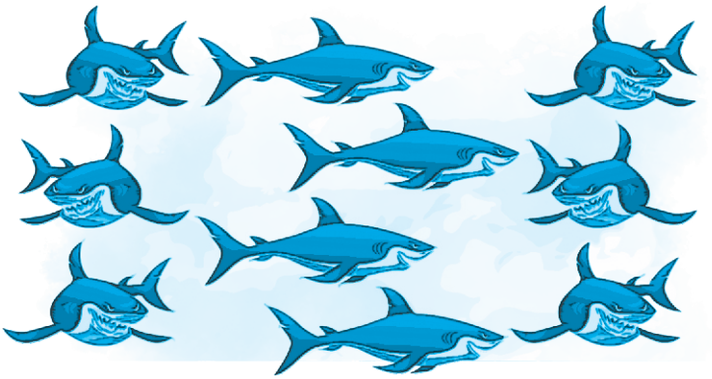

4 Count the objects and colour them accordingly.

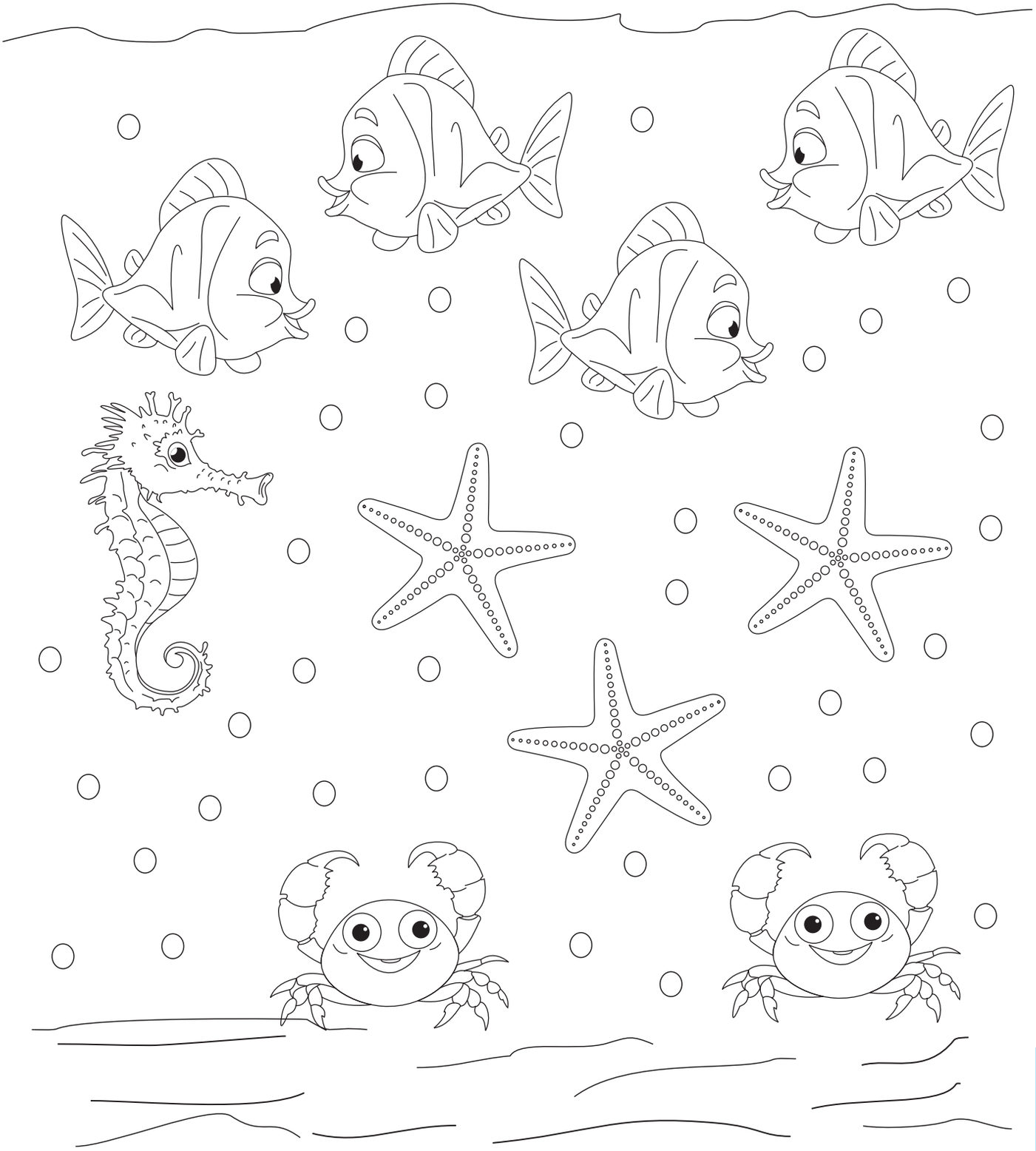

2 with red | 3 with yellow | 1 with blue | 4 with brown

5 Count forward and write the numbers in ascending order.

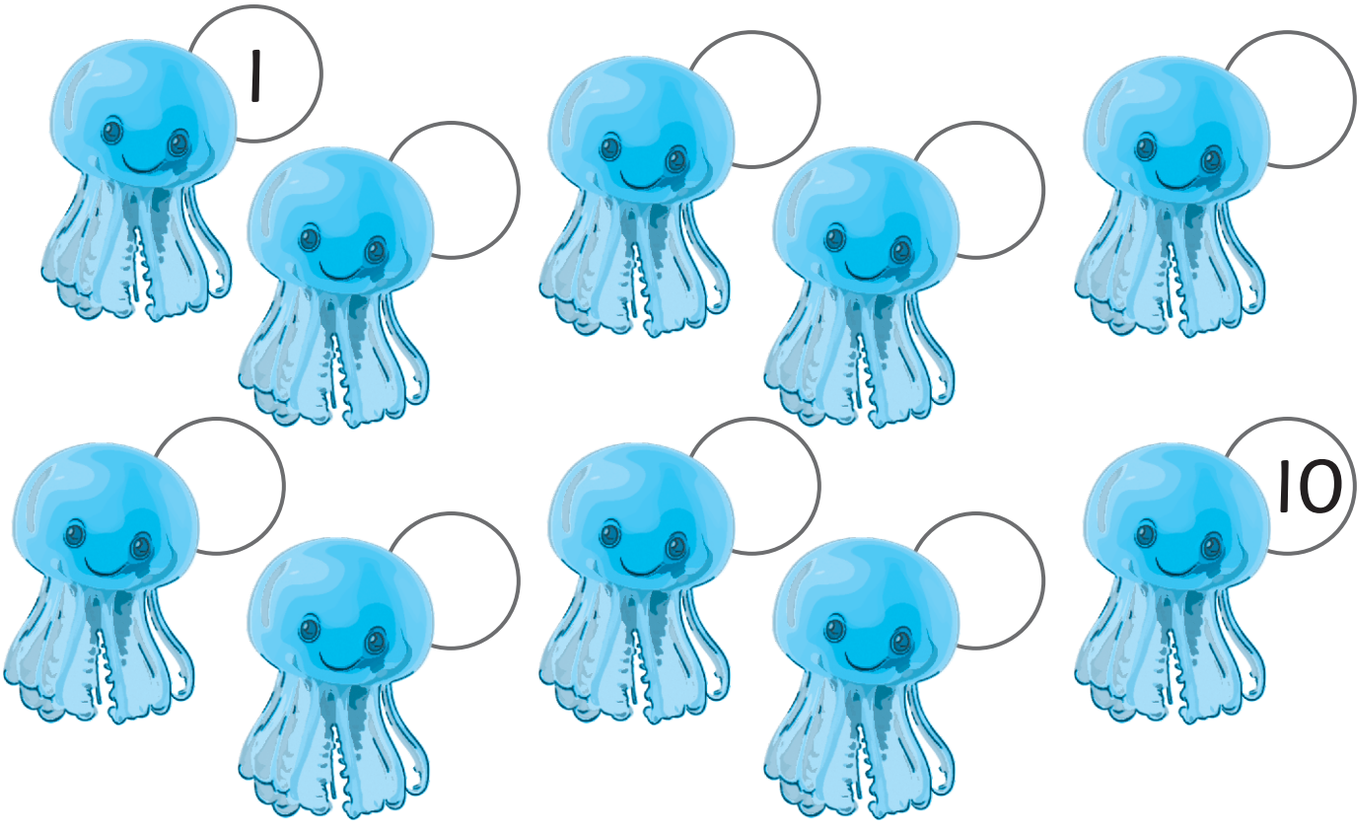

6 Count backwards and write the numbers in descending order.

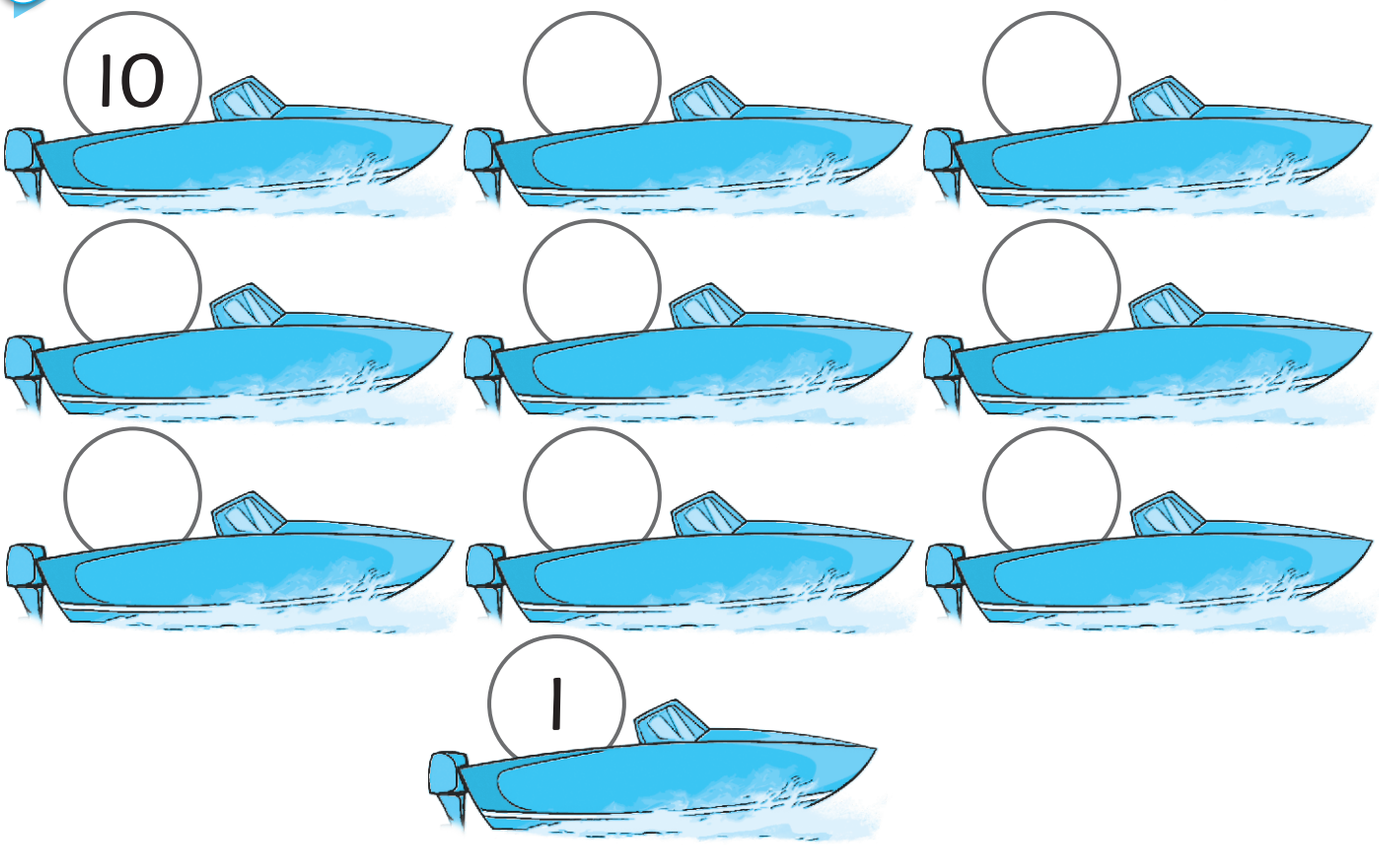

7 **Write the missing numbers in the circles.**

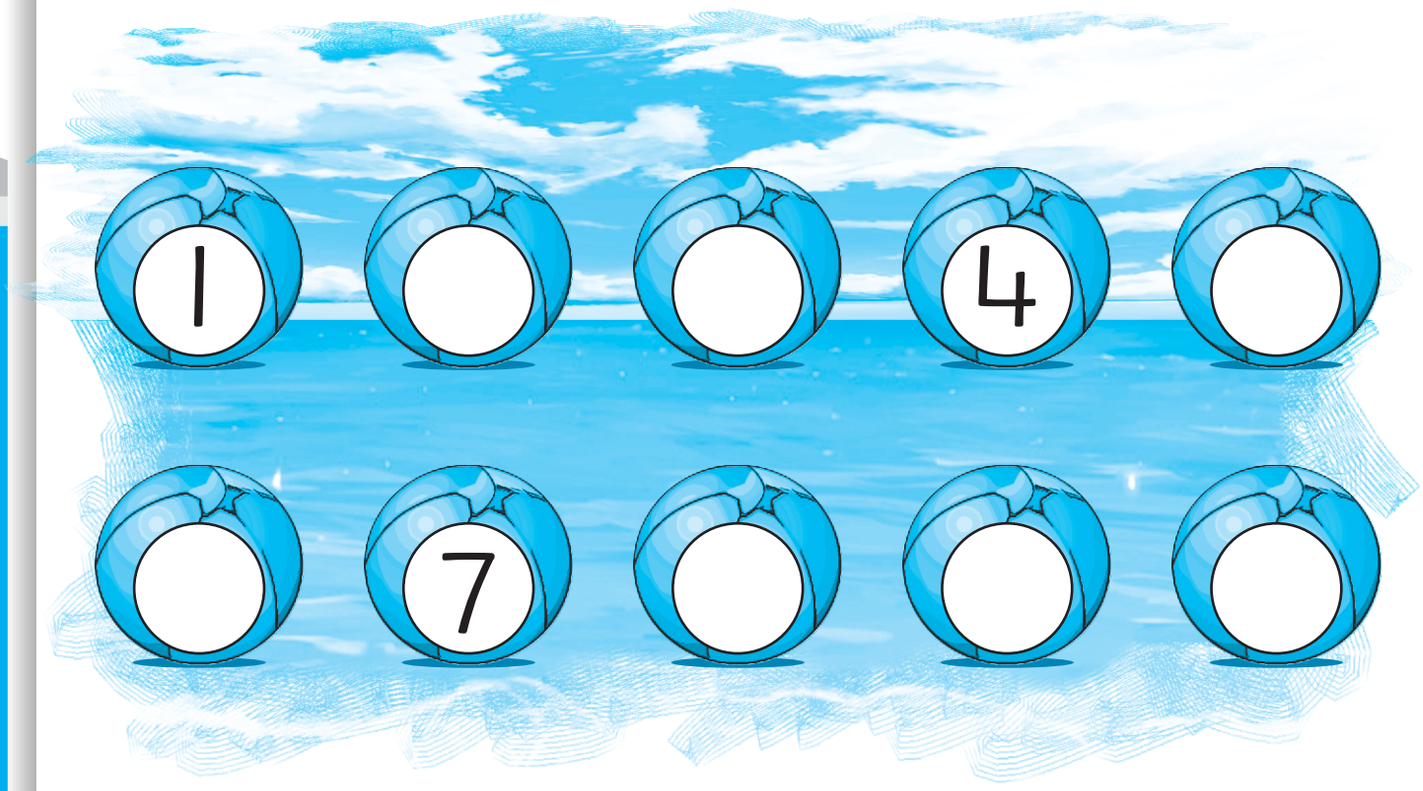

8 **Write the number names of the given numbers.**

1	2	3	4	5
_____	_____	_____	_____	_____
6	7	8	9	10
_____	_____	_____	_____	_____